Find the area of the following composite shapes.

Monday:

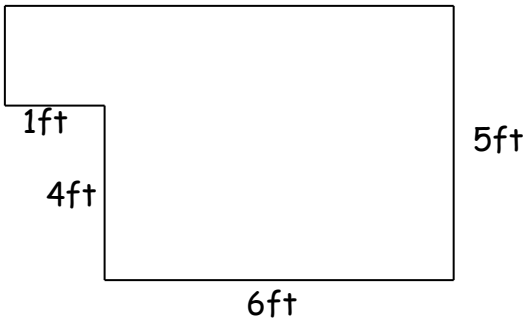

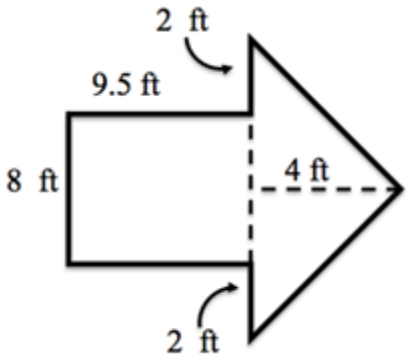

Tuesday

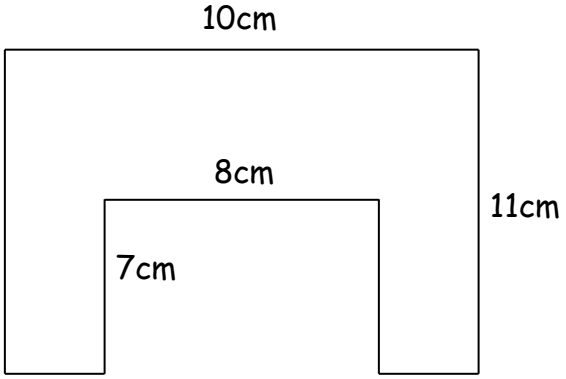

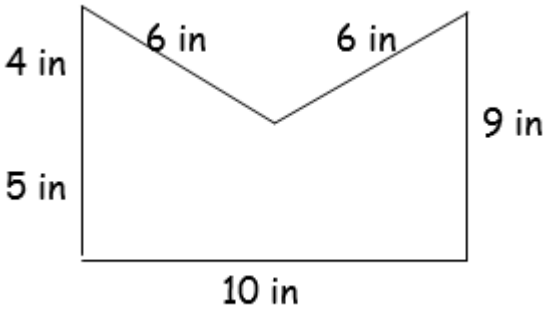

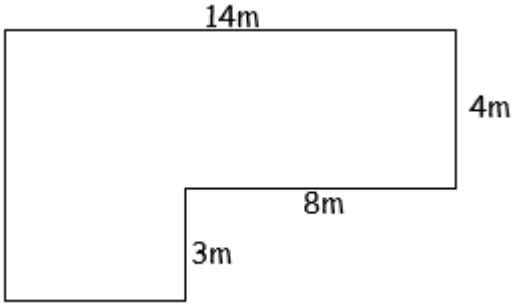

Wednesday:

1. Find the area of the yard.

2. If the cost of seeding is $1.15 per square meter, how much will it cost to seed the yard?

Thursday;

3. Find the perimeter of the yard for a fence.

4. If fencing costs $24.59 per meter, how much would it cost to fence the yard?